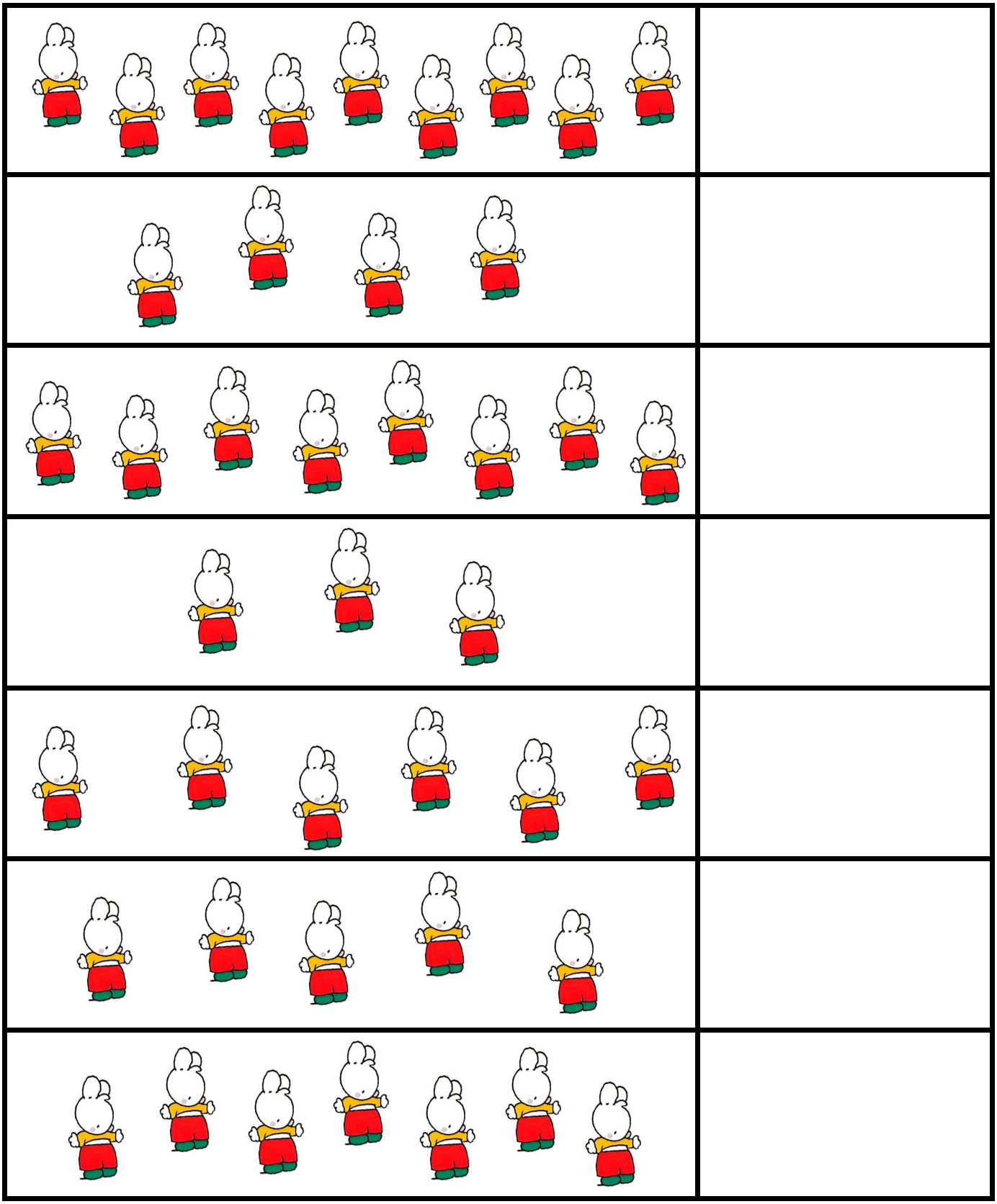

COLLE LE CHIFFRE QUI CORRESPOND À LA QUANTITÉ DE LAPINS

Maîtresse Lunicole

Prénom : _____

COLLE LE CHIFFRE QUI CORRESPOND À LA QUANTITÉ DE LAPINS

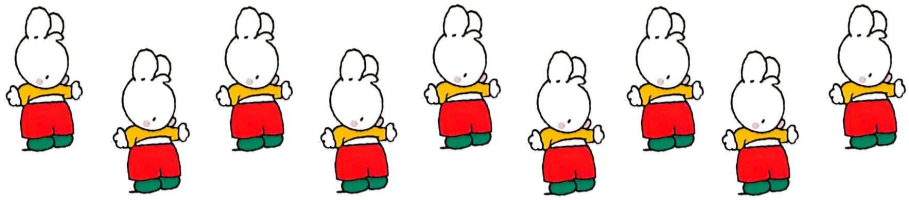	
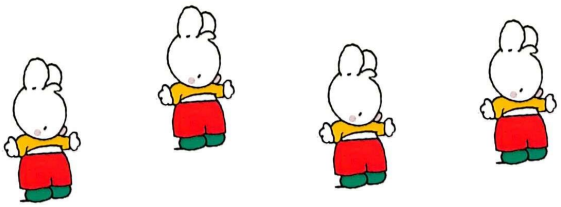	
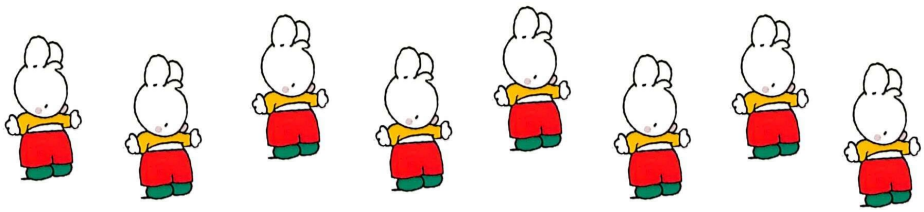	
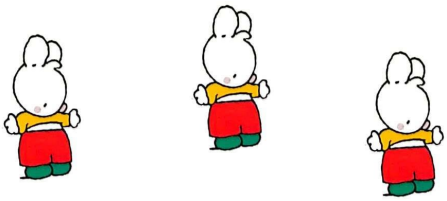	
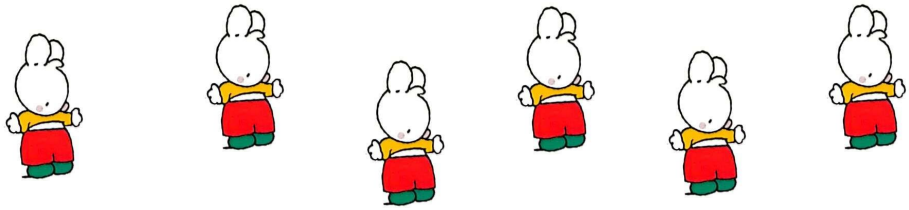	
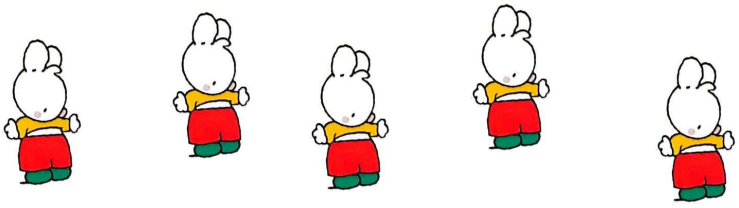	
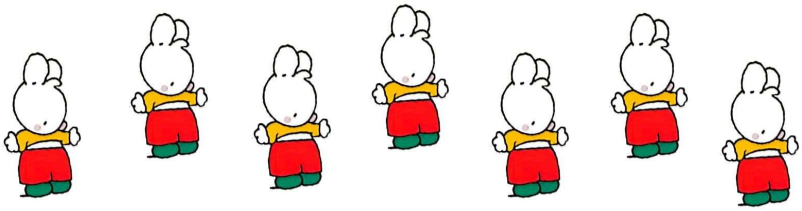	

Maîtresse Lunicole

Prénom : .....

LUNDI				MARDI				MERCREDI					JEUDI				VENDREDI					SAMEDI				DIMANCHE				
1	2	3	4	5	6	7	8	9	10	11	12	13	14	15	16	17	18	19	20	21	22	23	24	25	26	27	28	29	30	31
SEPTEMBRE			OCTOBRE			NOVEMBRE		DÉCEMBRE				JANVIER			FÉVRIER		MARS			AVRIL		MAI		JUIN		JUILLET			AOÛT	

Colle le chiffre qui correspond à la quantité d'escargots

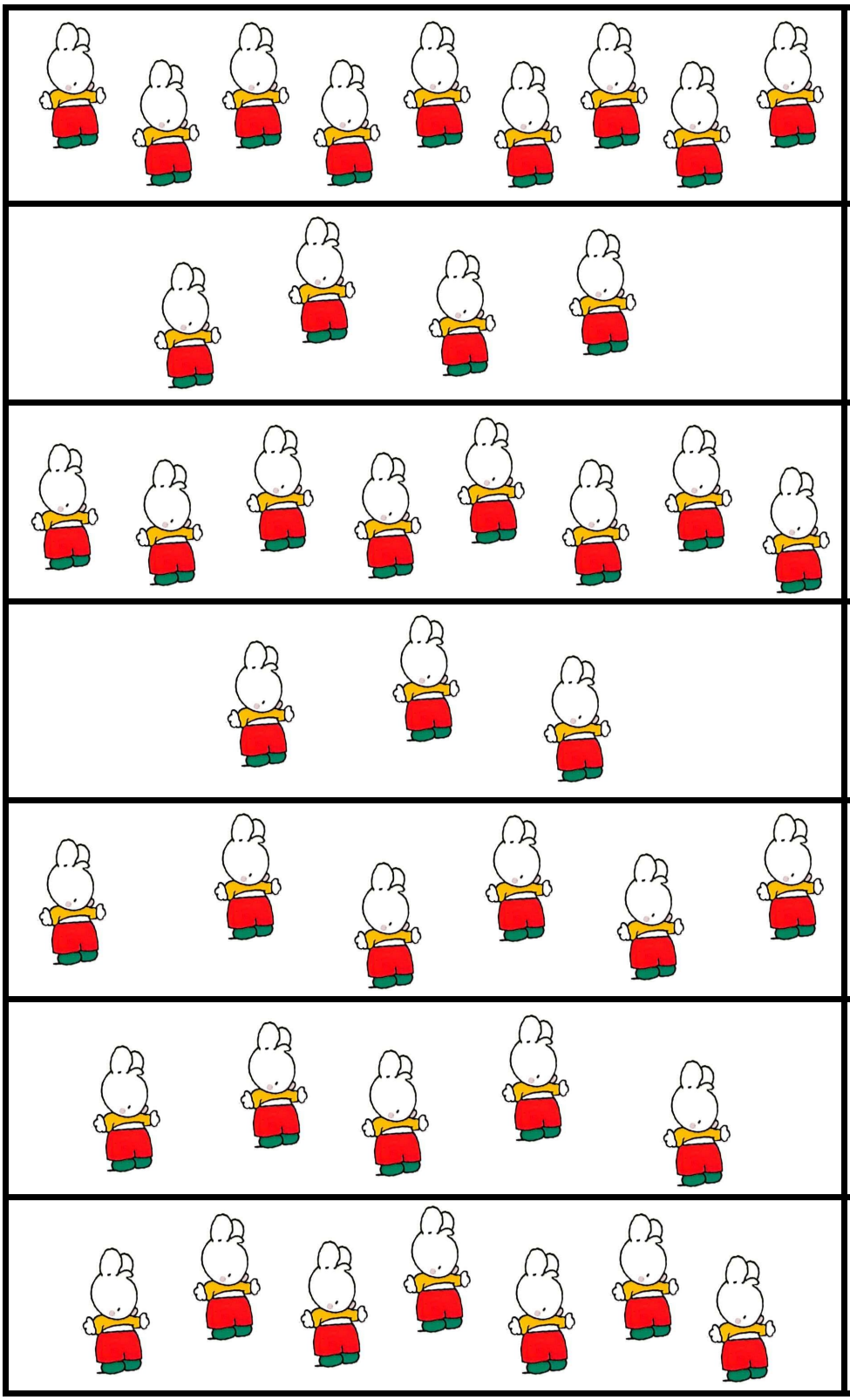

Maîtresse Lunicole

1	1	2	2	3	3
4	5	6	7	8	9

1	1	2	2	3	3
4	5	6	7	8	9

1	1	2	2	3	3
4	5	6	7	8	9

1	1	2	2	3	3
4	5	6	7	8	9