	ÉCRIS LE CHIFFRE QUI CORRESPOND À LA QUANTITÉ DE CHAPEAUX

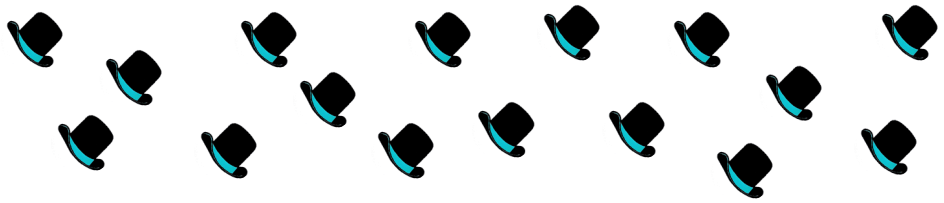	_ _ _ _ _ _
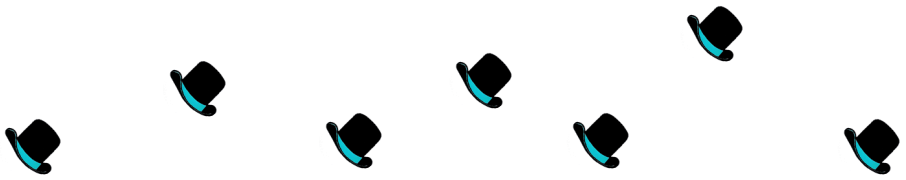	_ _ _ _ _ _
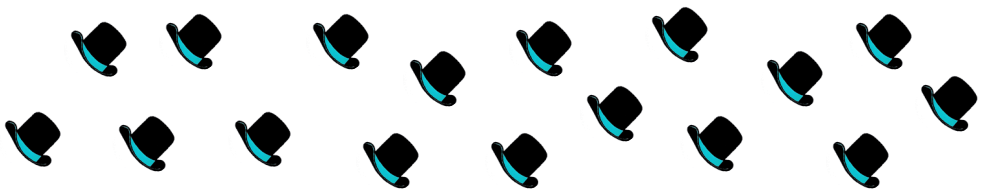	_ _ _ _ _ _
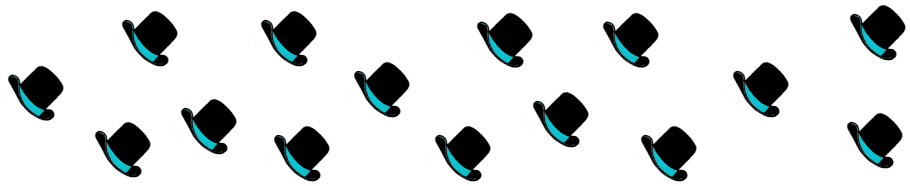	_ _ _ _ _ _
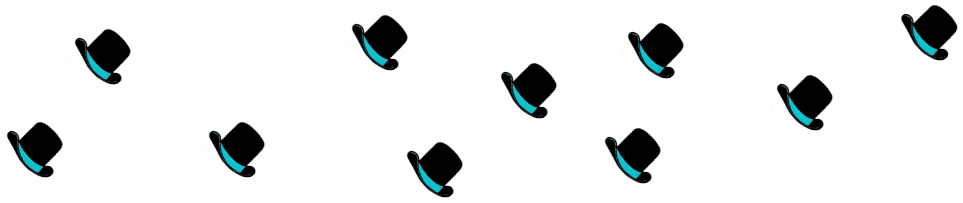	_ _ _ _ _ _
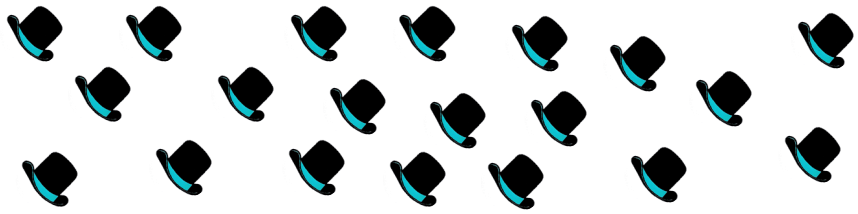	_ _ _ _ _ _
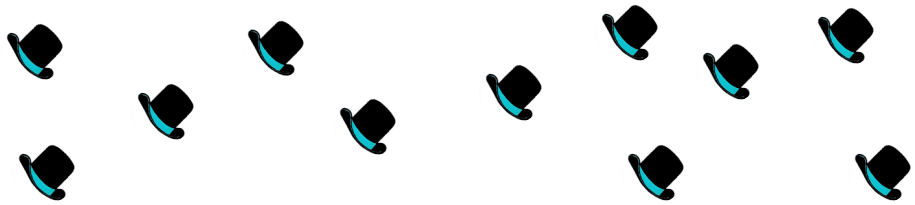	_ _ _ _ _ _

Maîtresse Lunicole