ÉCRIS LE NOMBRE QUI CORRESPOND À LA QUANTITÉ DE CHENILLES

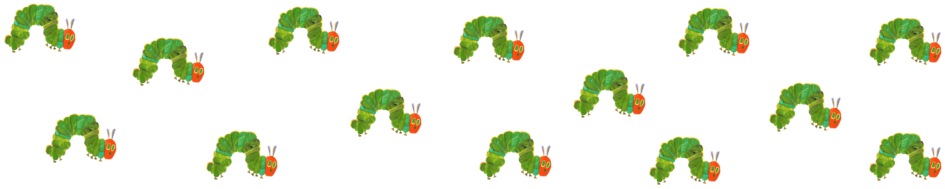	_ _ _ _ _ _
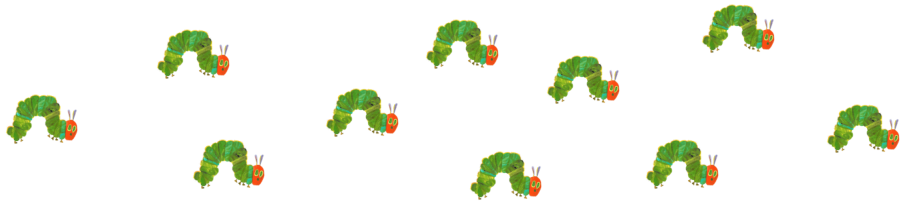	_ _ _ _ _ _
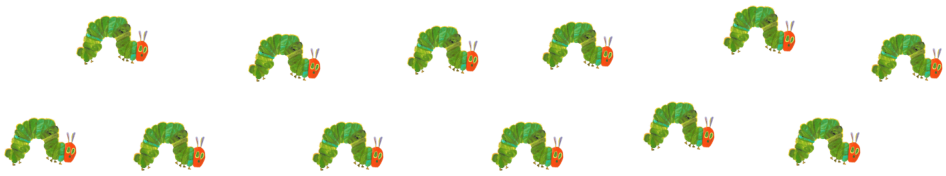	_ _ _ _ _ _
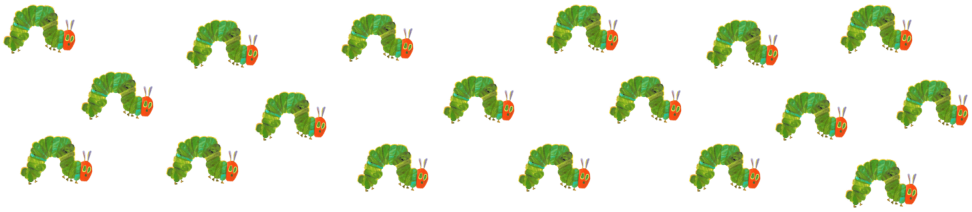	_ _ _ _ _ _
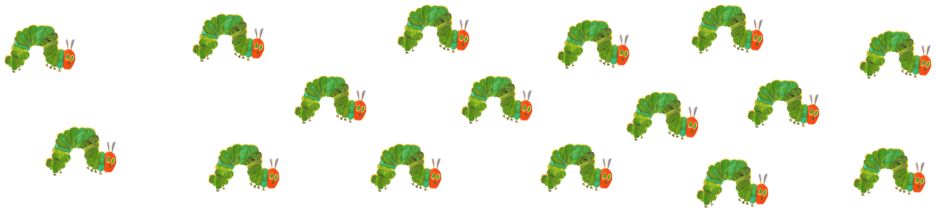	_ _ _ _ _ _
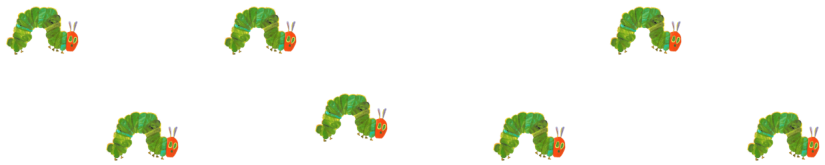	_ _ _ _ _ _
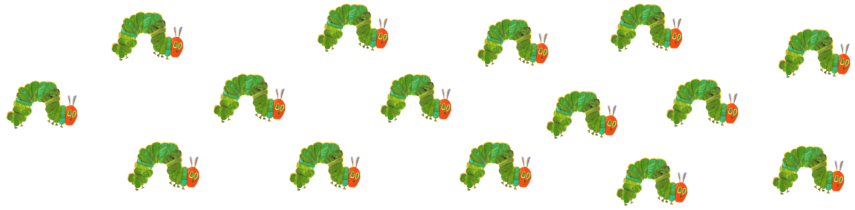	_ _ _ _ _ _

Maîtresse Lunicole

Prénom : _____

ÉCRIS LE NOMBRE QUI CORRESPOND À LA QUANTITÉ DE CHENILLES

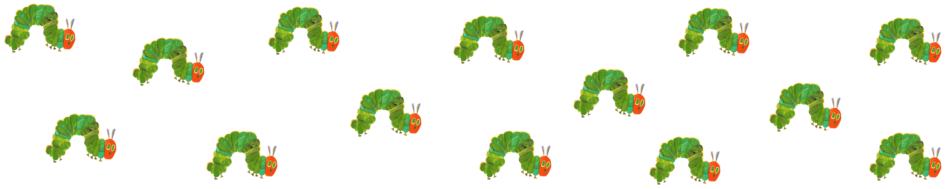	_ _ _ _ _ _
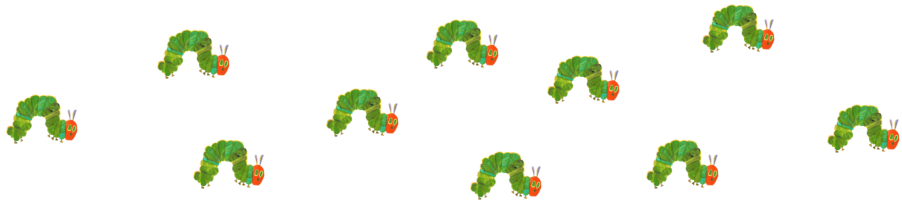	_ _ _ _ _ _
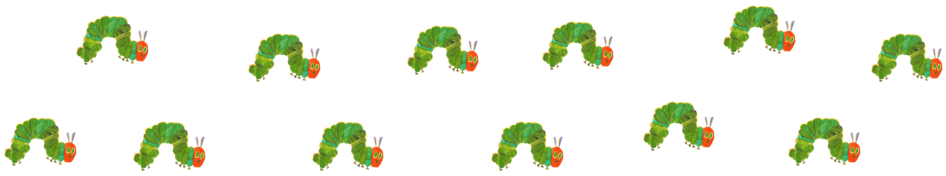	_ _ _ _ _ _
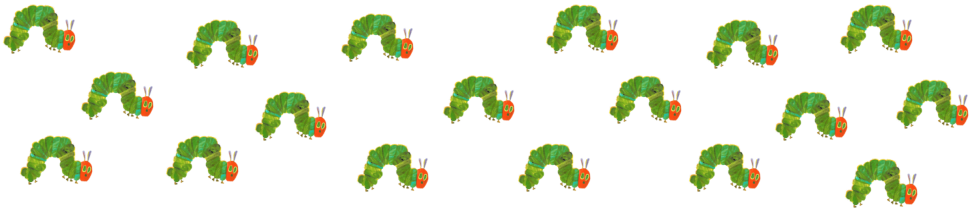	_ _ _ _ _ _
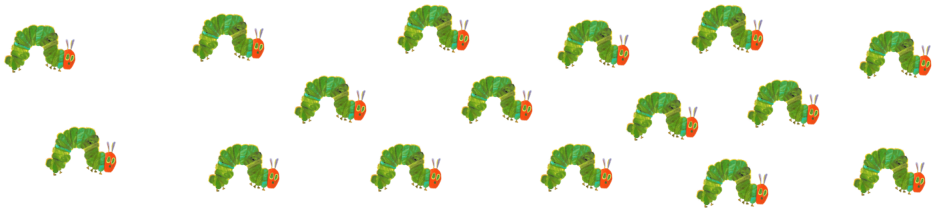	_ _ _ _ _ _
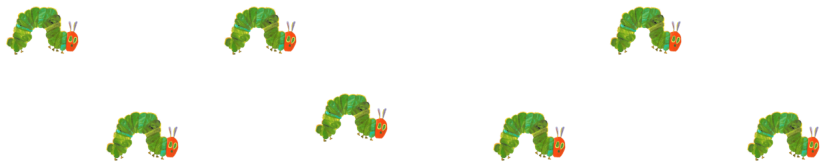	_ _ _ _ _ _
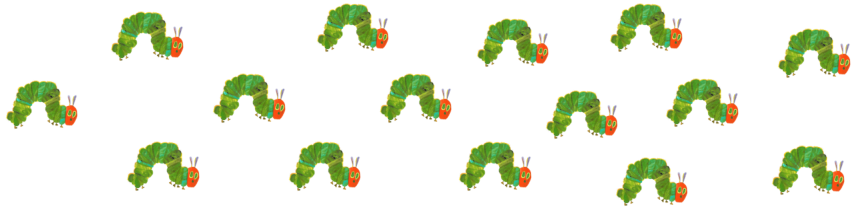	_ _ _ _ _ _

Maîtresse Lunicole

Prénom : .....

LUNDI				MARDI				MERCREDI					JEUDI				VENDREDI					SAMEDI				DIMANCHE				
1	2	3	4	5	6	7	8	9	10	11	12	13	14	15	16	17	18	19	20	21	22	23	24	25	26	27	28	29	30	31
SEPTEMBRE			OCTOBRE			NOVEMBRE		DÉCEMBRE				JANVIER			FÉVRIER		MARS			AVRIL		MAI		JUIN		JUILLET			AOÛT	

Écris le nombre qui correspond à la quantité de chenilles

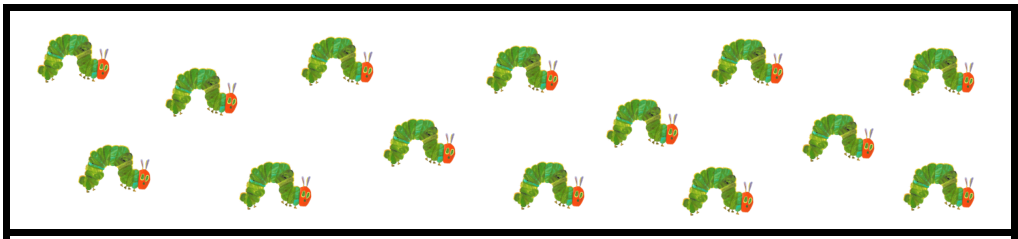

_ _ _ _ _ _

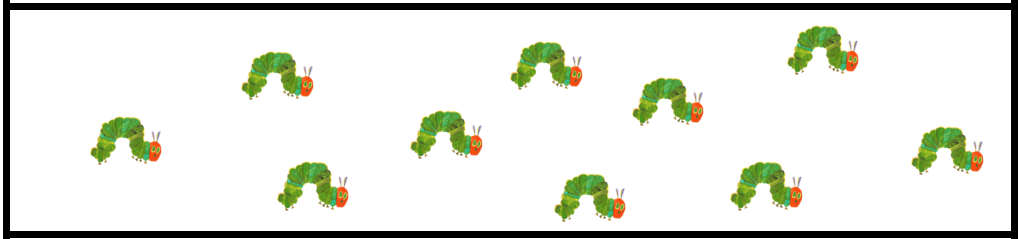

_ _ _ _ _ _

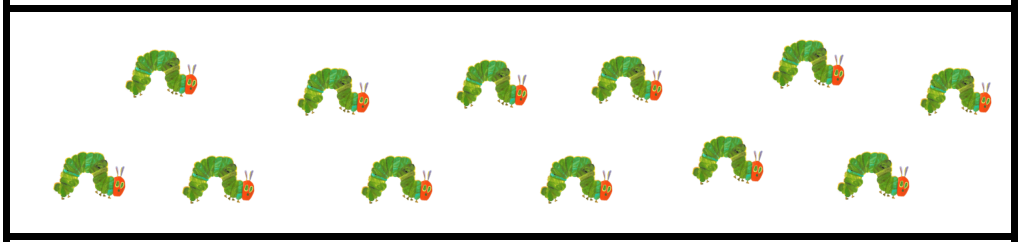

_ _ _ _ _ _

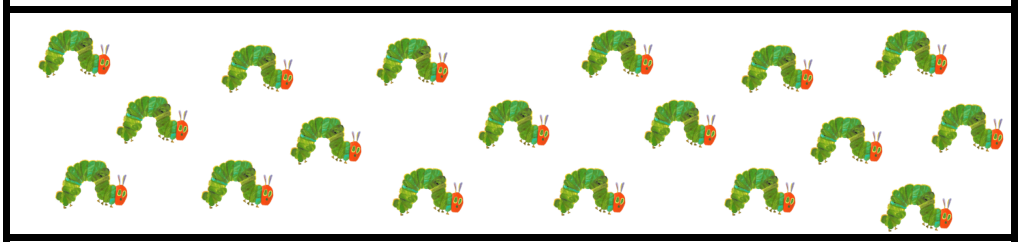

_ _ _ _ _ _

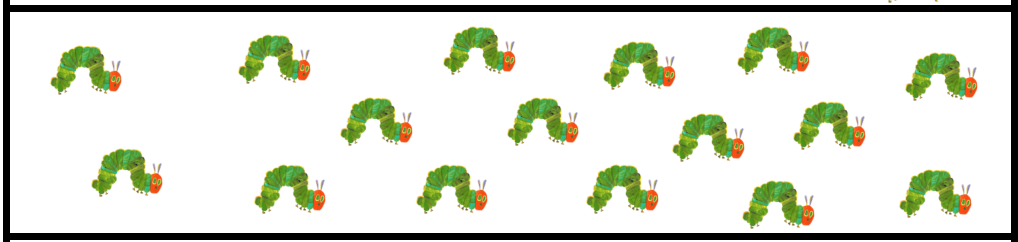

_ _ _ _ _ _

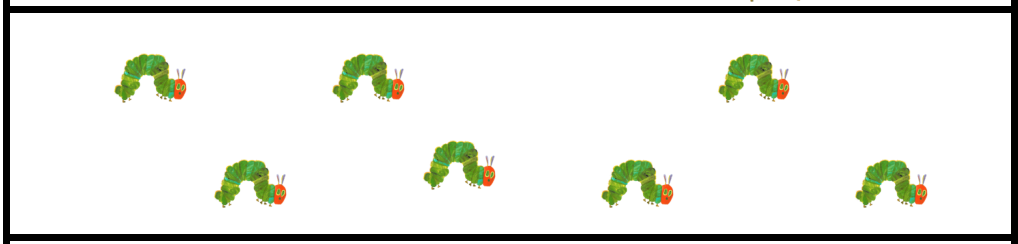

_ _ _ _ _ _

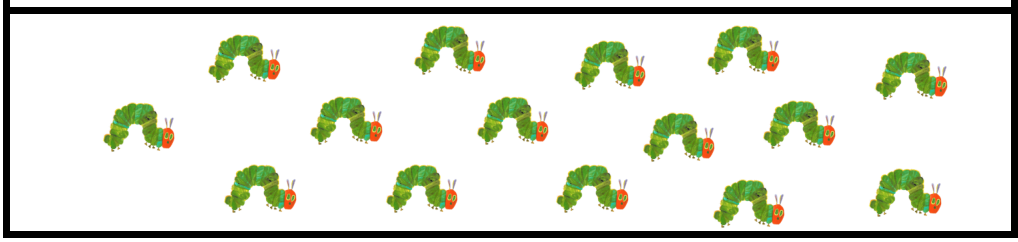

_ _ _ _ _ _

Maîtresse Lunicole